Progression in Addition Calculations

A1: Objects and pictures

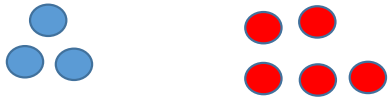

If I have 3 and then 5 more, how many altogether? Answer = 8

A2: Objects and Pictures

Largest number first

Counting on

5 + 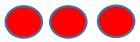

5 + 3 = 8

A3: Counting on

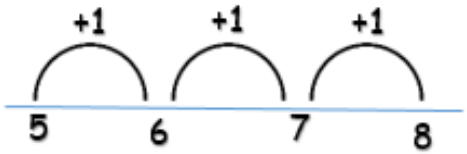

Largest number first

5 + 3 = 8

A4: Counting in jumps

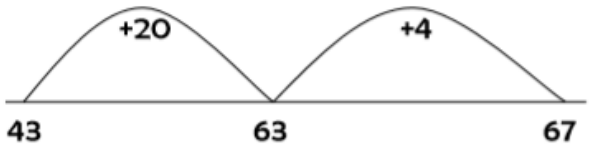

43 + 24 = 67

A5: Partitioning

4	3	+	2	4	=		
4	0	+	2	0	=	6	0
	3	+		4	=		7
						6	7

A6: Partition jot

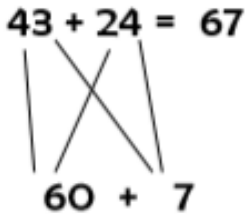

A7: Column addition with carrying

	H	T	U
	6	8	7
+	2	4	8
	9	3	5
	1	1	